NAME: _____

MR. R.

mathstory.com

CIRCLE ALL THE SHAPES THAT HAVE 1/4 SHADED

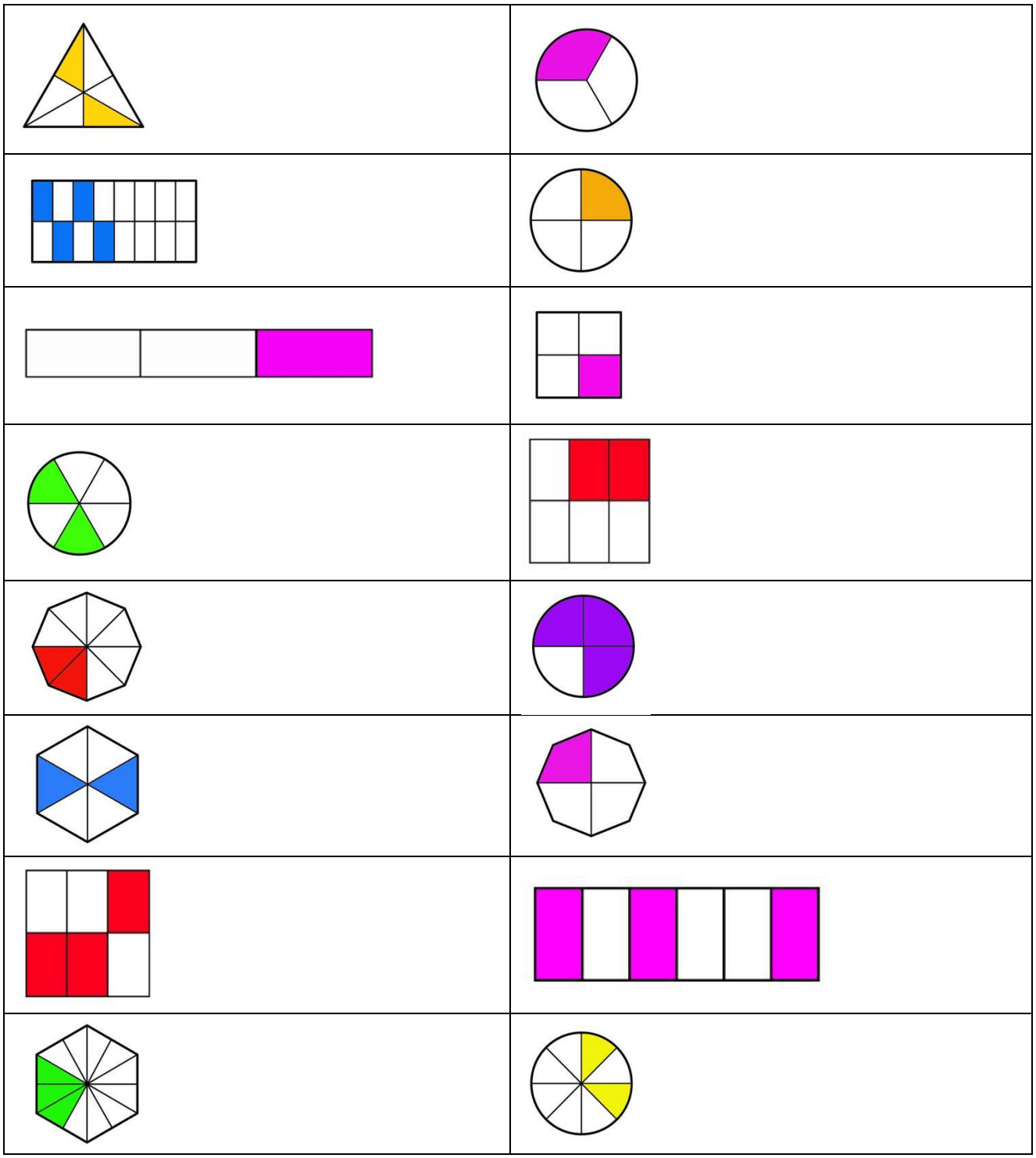

Challenge: Write the fractions for the shapes that don't have 1/4 shaded!