MR. R.

mathstory.com

NAME: _____

USING VARIABLES TO WRITE EQUATIONS

THE MATH RESTAURANT		
ITEM	PRICE	VARIABLE
Ice Cream	$5	I
Popcorn	$8	P
Pizza	$12	X

USE THE MENU ABOVE TO WRITE EQUATIONS FOR THE FOLLOWING FOOD ORDERS!

	FOOD ORDER	EQUATION
	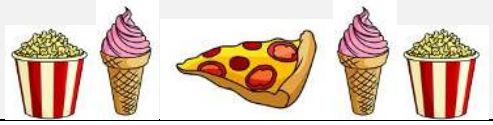	2P + X + 2I = $38
1.	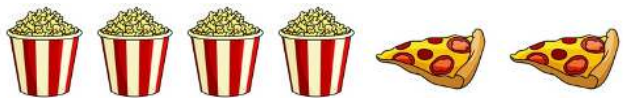	
2.	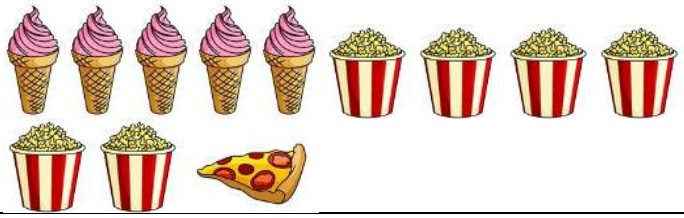	
3.	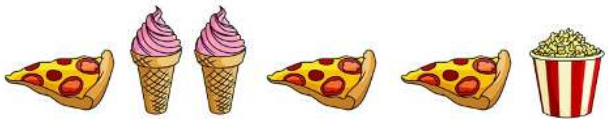	
4.	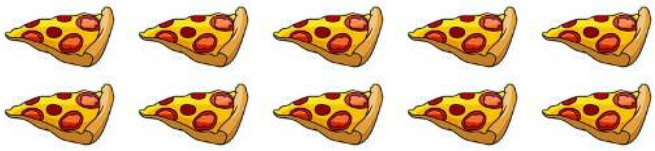	
5.	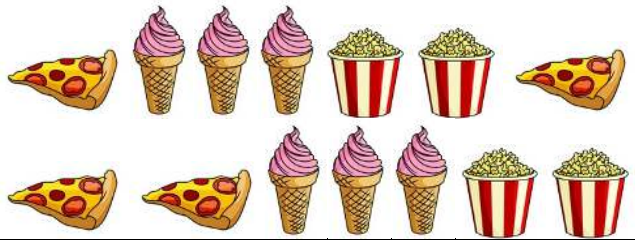	