
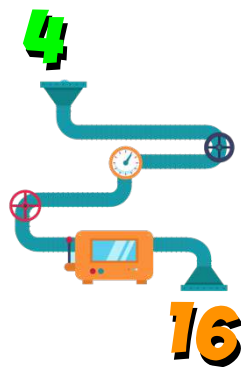
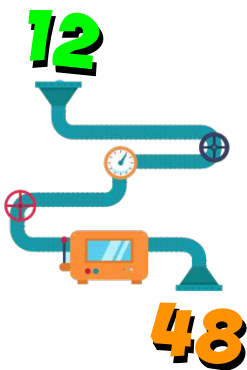
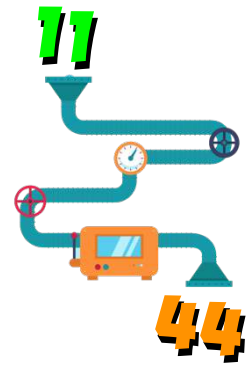
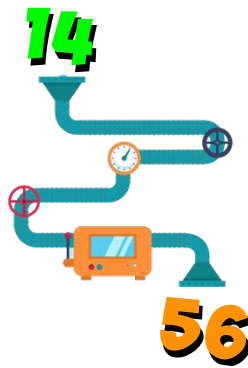
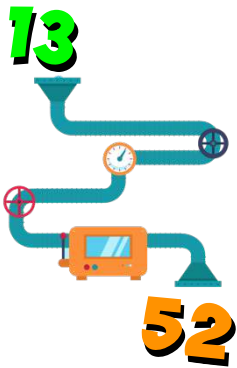


NAME: \_\_\_\_\_

Every machine on the page performs the same function. Look at the input number and output number to figure out what the function is.

### DETERMINE THE RULE OF THE INPUT - OUTPUT MACHINE



WHAT IS THE MACHINE'S FUNCTION? \_\_\_\_\_