MR. R.
mathstory.com

NAME: _____

Solve the Function Tables

(Solve the Rule and Fill in the Blanks)

INPUT	OUTPUT
3	27
4	36
?	72
9	81
7	?

What is the Rule? _____

INPUT	OUTPUT
36	9
16	4
20	
48	12
80	

What is the Rule? _____

INPUT	OUTPUT
7	25
8	26
9	27
10	?
?	55

What is the Rule? _____

INPUT	OUTPUT
9	28
7	22
6	19
?	25
11	34

What is the Rule? _____